Number/Size/Color/Place - 1

More Sea Things

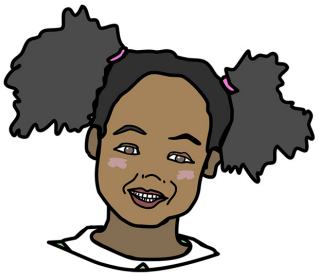

What do you see in the sea?

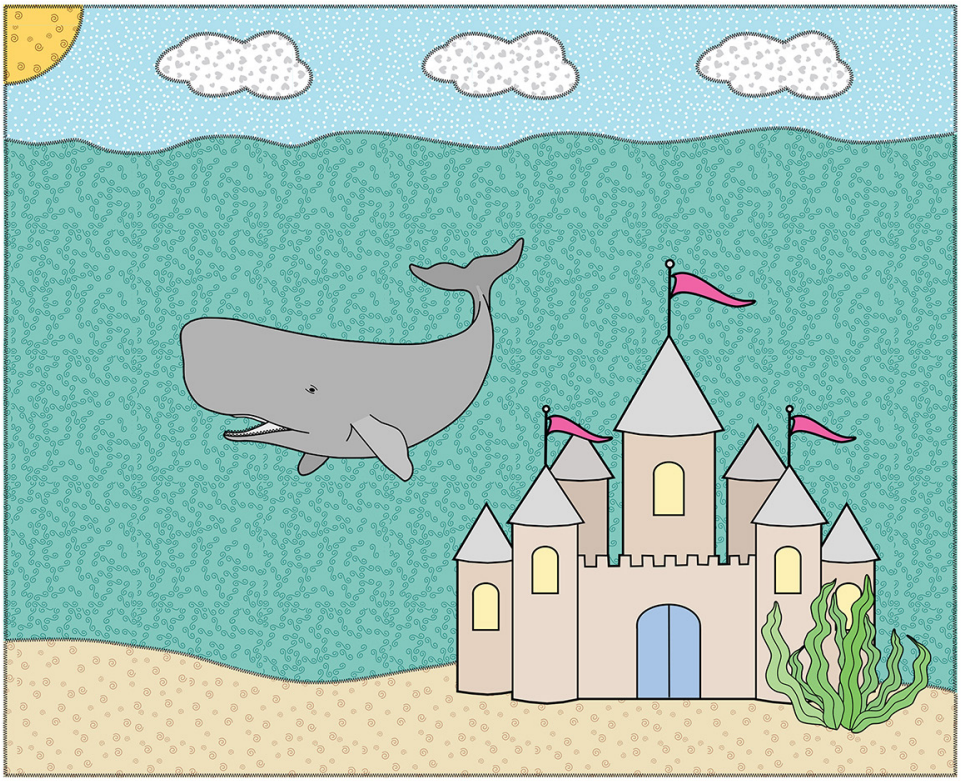

I see a whale.

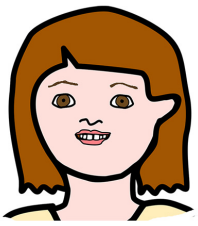

PageProArts - Copyright © 2013 All Rights

Number/Size/Color/Place - 2

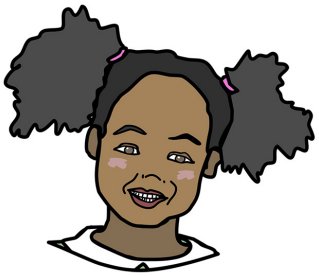

How many sea things do you see?

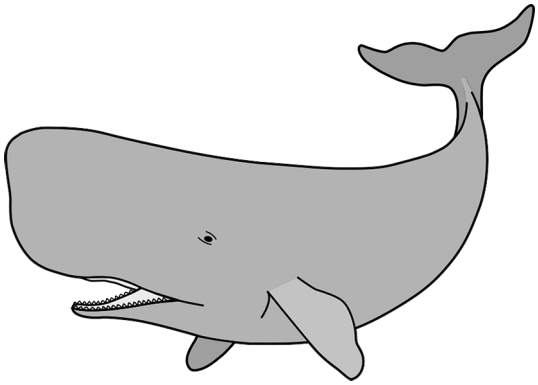

1

1 sea thing

1

I see one whale.

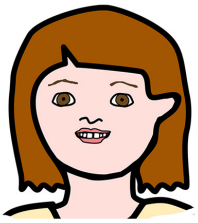

 PageProArts - Copyright © 2013 All Rights

Number/Size/Color/Place - 3

More Sea Things

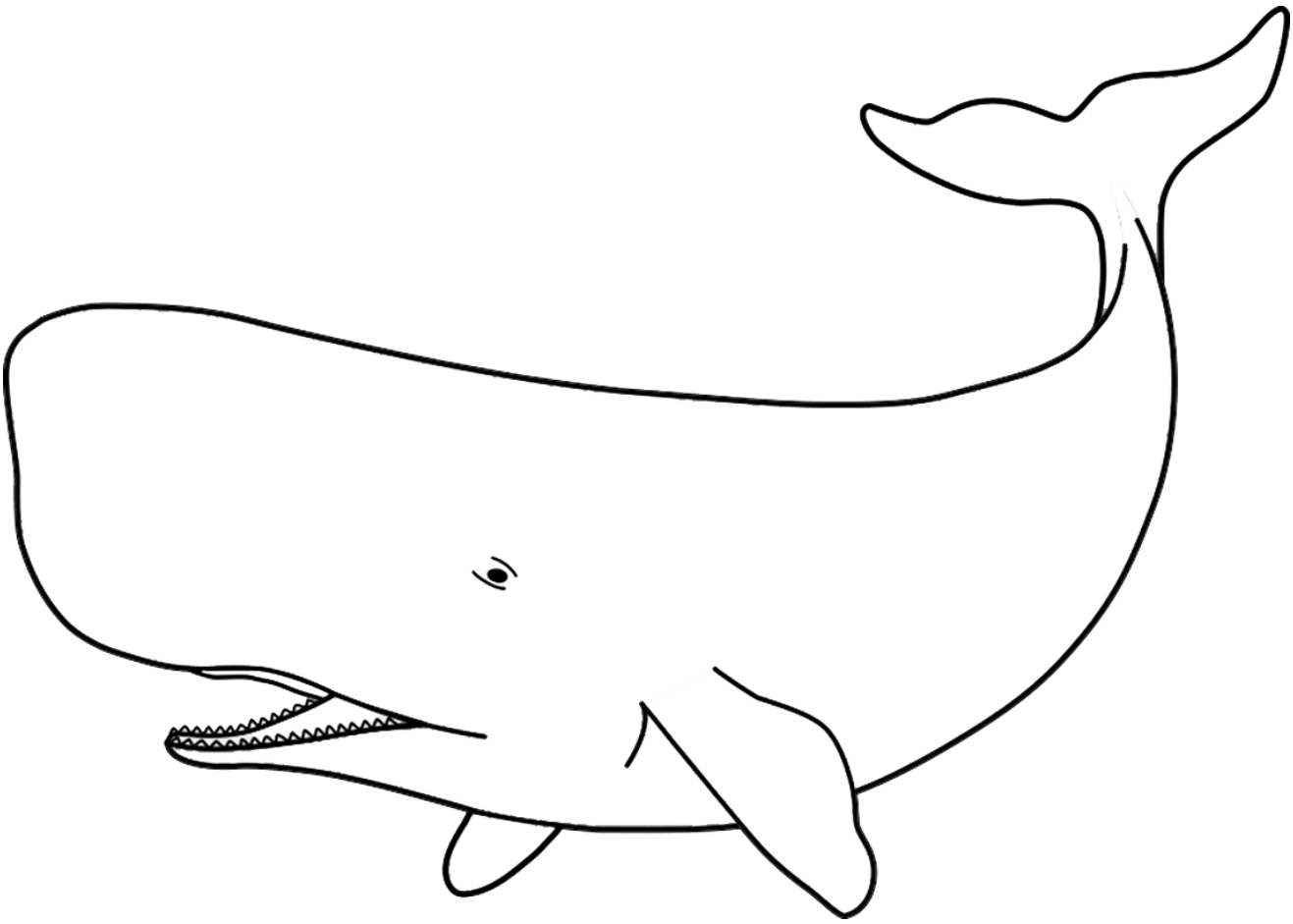

1 whale

1

 PageProArts - Copyright © 2013 All Rights

Number/Size/Color/Place - 4

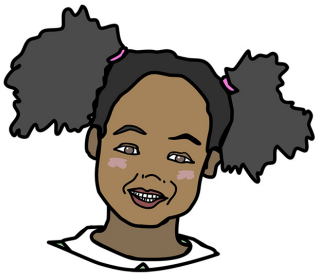

What do you see, now?

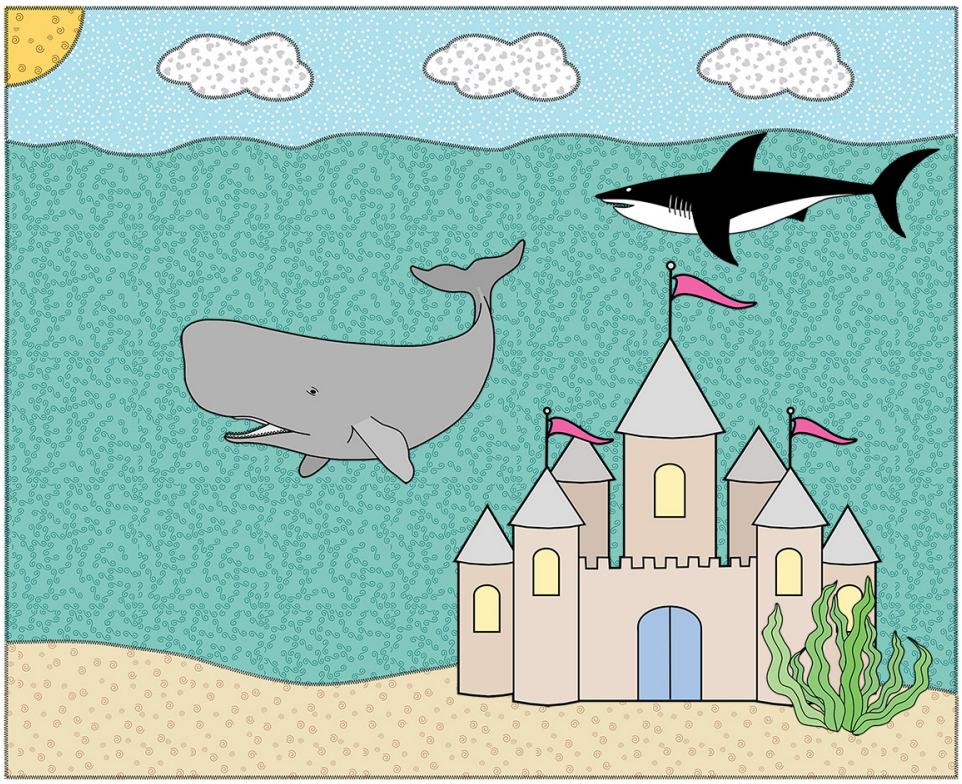

I see one more sea thing.

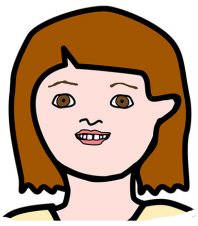

I see a shark.

 PageProArts - Copyright © 2013 All Rights

Number/Size/Color/Place - 5

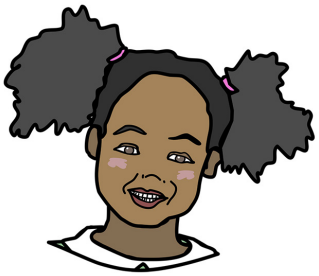

How many sea things do you see, now?

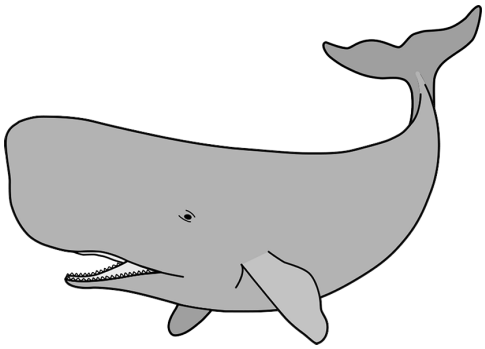

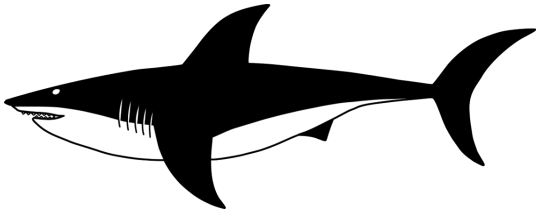

2

2

2 sea things

I see **two** sea things.
I see a **whale** and a **shark.**

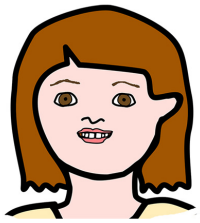

 PageProArts - Copyright © 2013 All Rights

Number/Size/Color/Place - 6

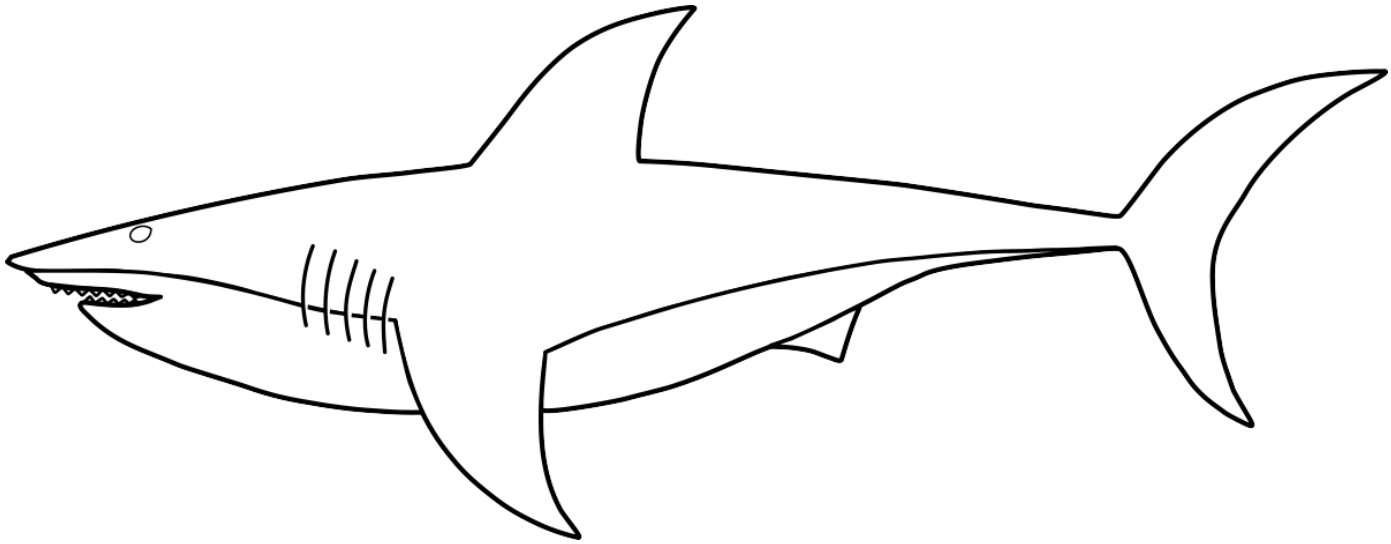

1 shark

1

 PageProArts - Copyright © 2013 All Rights

Number/Size/Color/Place - 7

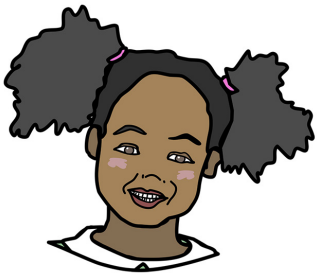

What do you see, now?

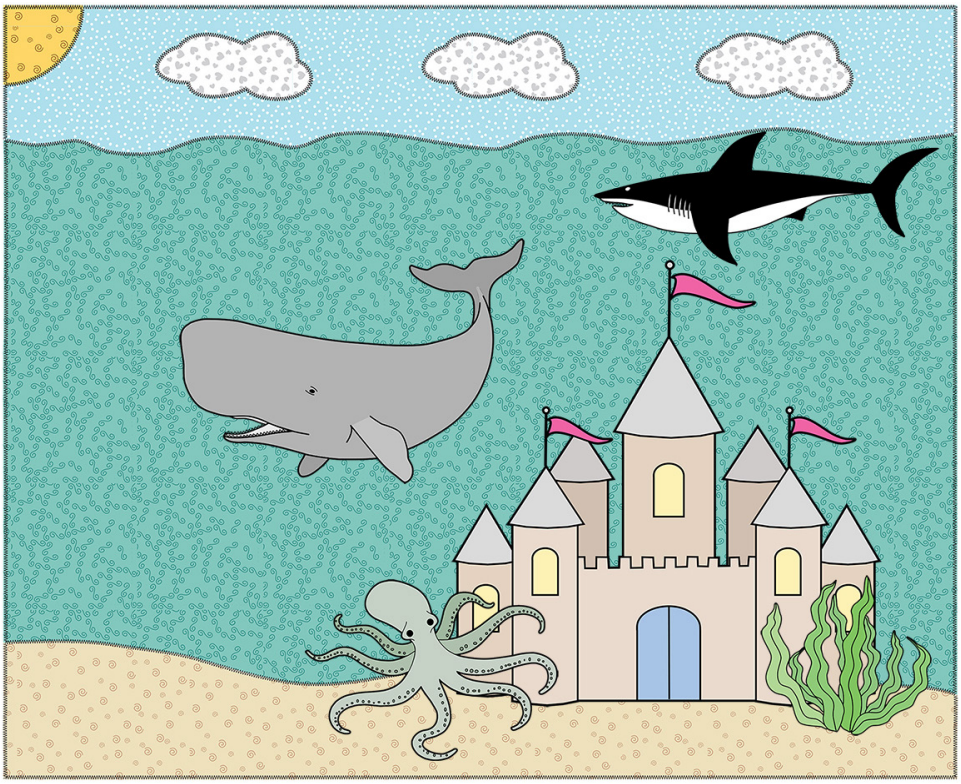

I see one more sea thing.
I see an octopus.

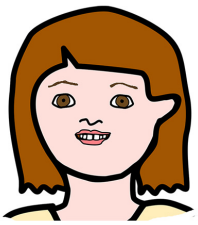

 PageProArts - Copyright © 2013 All Rights

Number/Size/Color/Place - 8

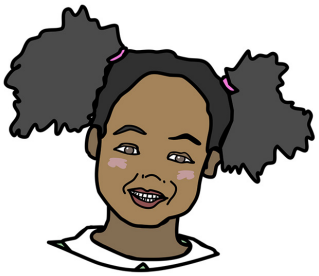

How many sea things do you see, now?

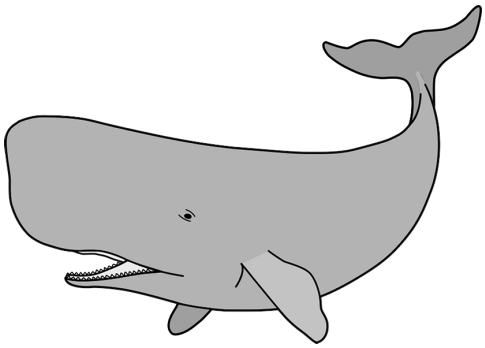

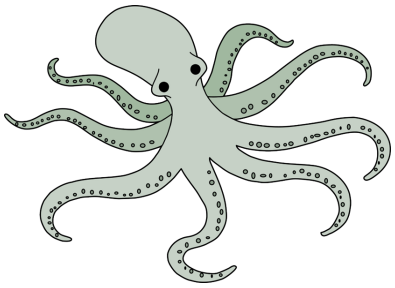

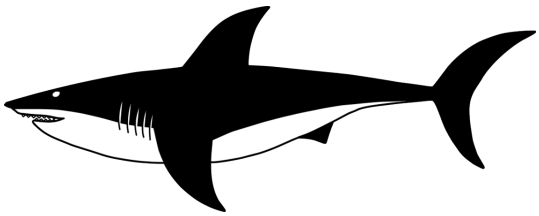

3

3

3 sea things

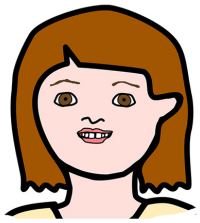

I see **three** sea things.
I see a **whale**, a **shark**,
and an **octopus**.

 PageProArts - Copyright © 2013 All Rights

Number/Size/Color/Place - 9

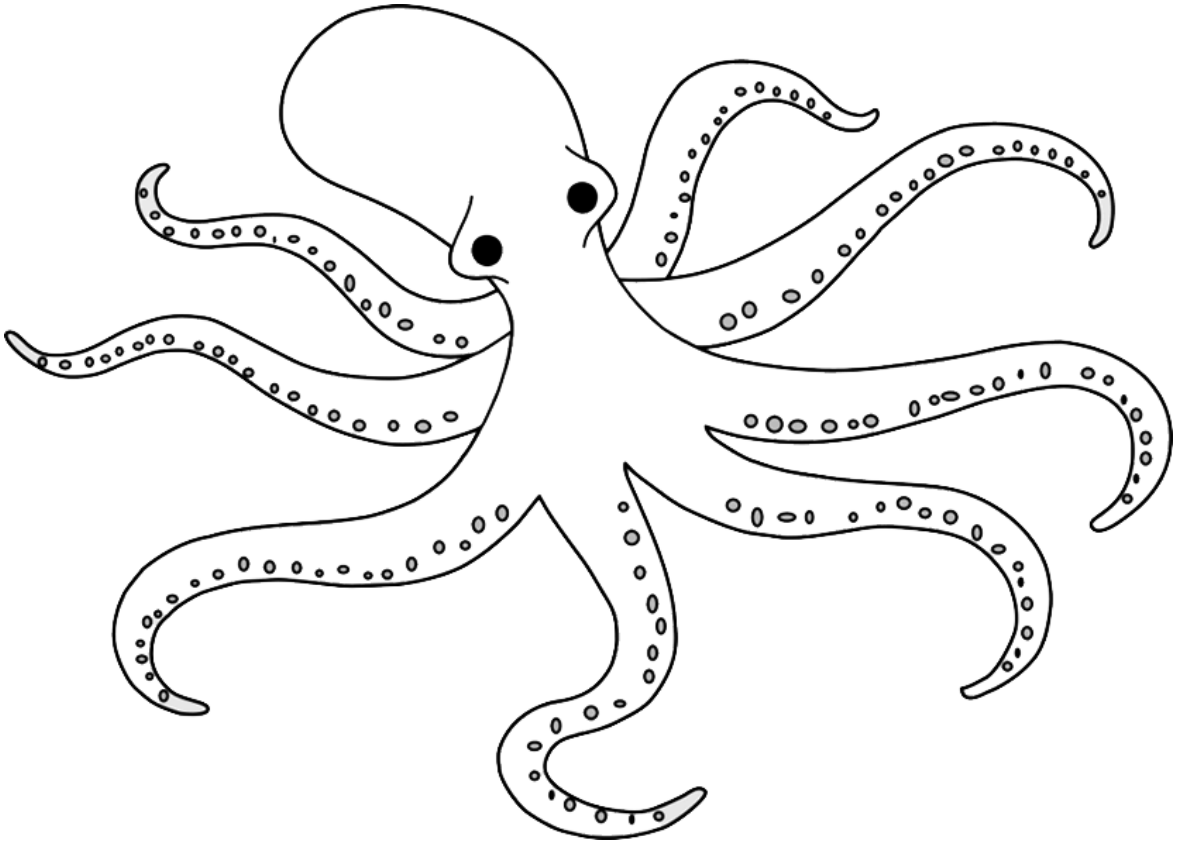

1 octopus

1

 PageProArts - Copyright © 2013 All Rights

Number/Size/Color/Place - 10

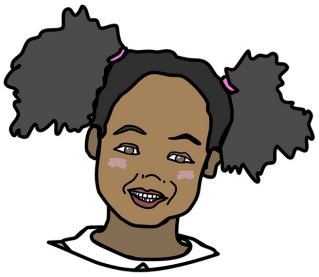

What do you see, now?

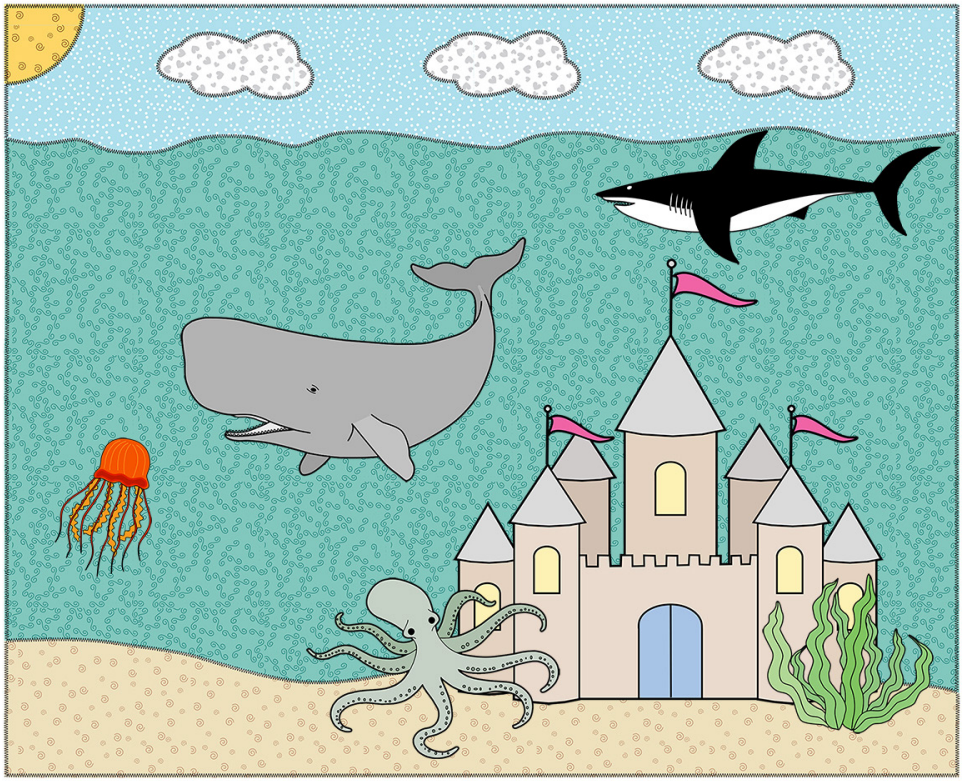

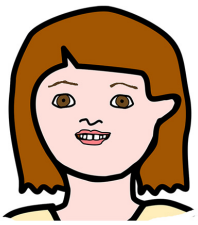

I see one more sea thing.
I see a jellyfish.

 PageProArts - Copyright © 2013 All Rights

Number/Size/Color/Place - 11

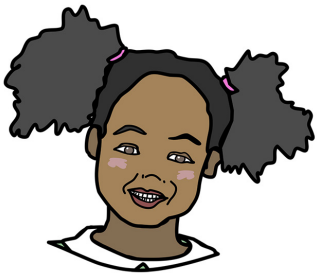

How many sea things do you see, now?

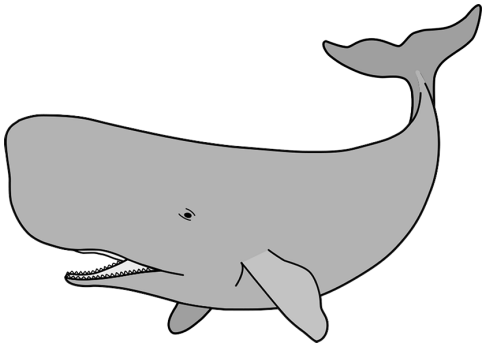

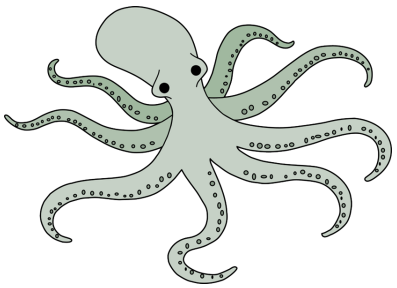

4

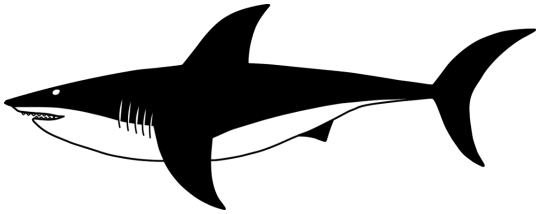

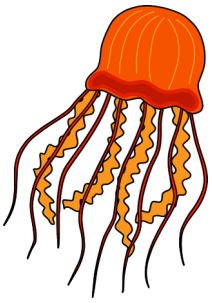

4

4 sea things

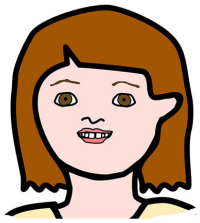

I see four sea things.
I see a whale, a shark,
an octopus, and a jellyfish.

 PageProArts - Copyright © 2013 All Rights

Number/Size/Color/Place - 12

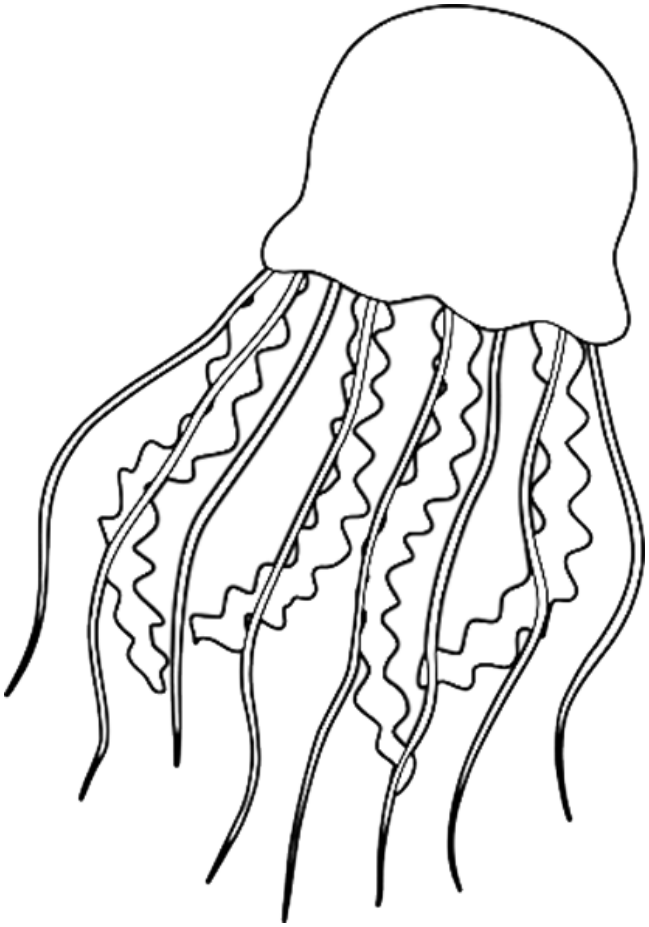

1 jellyfish

1

 PageProArts - Copyright © 2013 All Rights

Number/Size/Color/Place - 13

More Sea Things

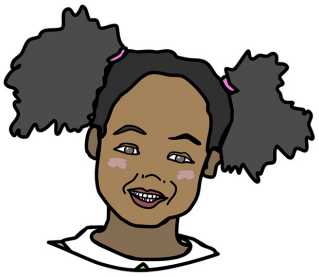

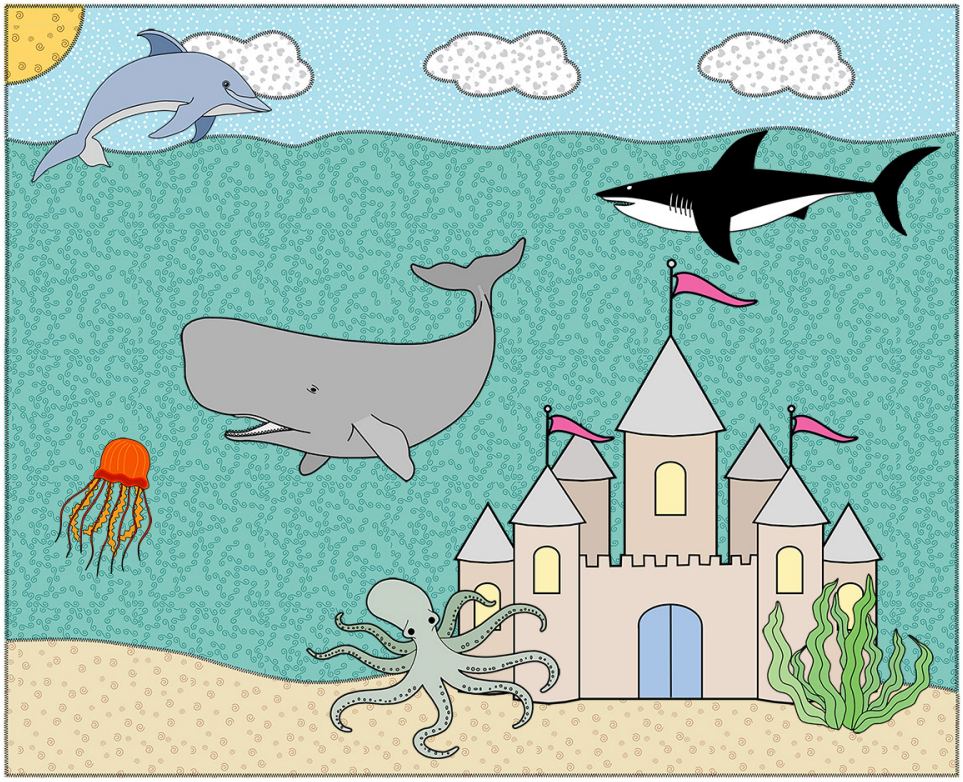

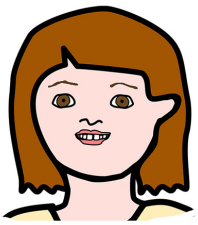

What do you see, now?

I see one more sea thing.
I see a dolphin.

PageProArts - Copyright © 2013 All Rights

Number/Size/Color/Place - 14

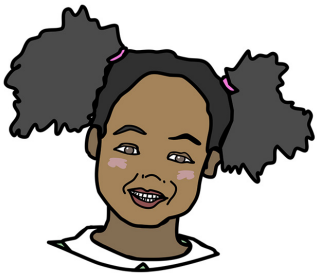

How many sea things do you see, now?

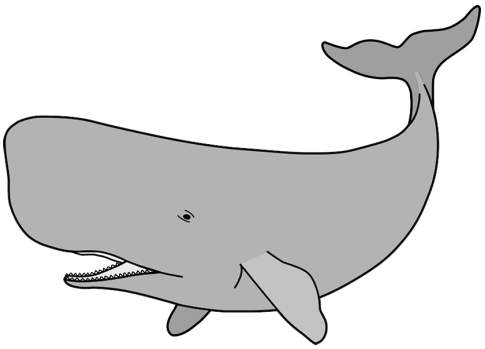

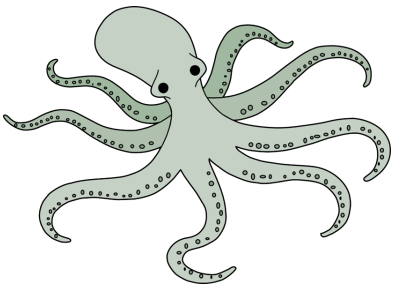

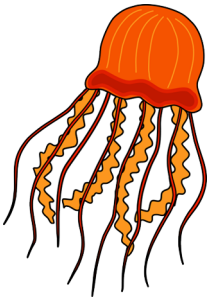

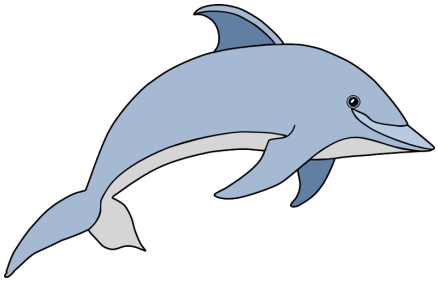

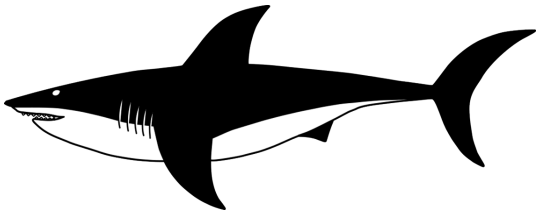

5

5

5 sea things

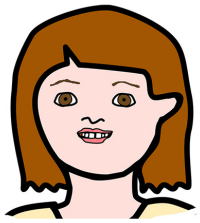

I see **five** sea things.
I see a **whale**, a **shark**,
an **octopus**, a **jellyfish**,
and a **dolphin**.

PageProArts - Copyright © 2013 All Rights

Number/Size/Color/Place - 15

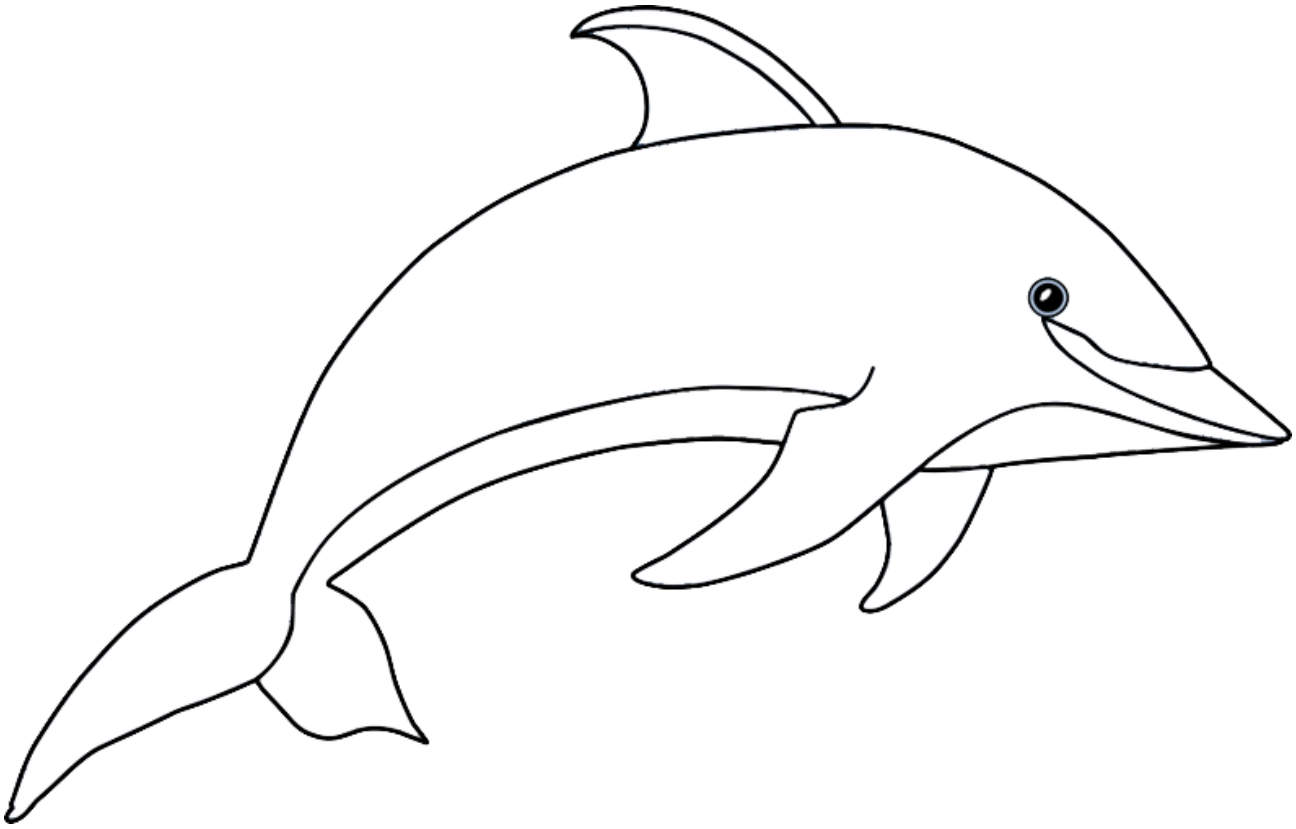

1 dolphin

1

 PageProArts - Copyright © 2013 All Rights

Number/Size/Color/Place - 16

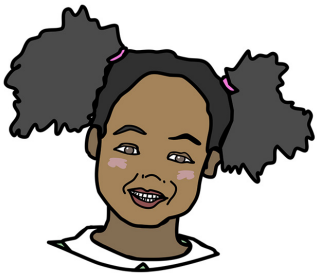

What do you see, now?

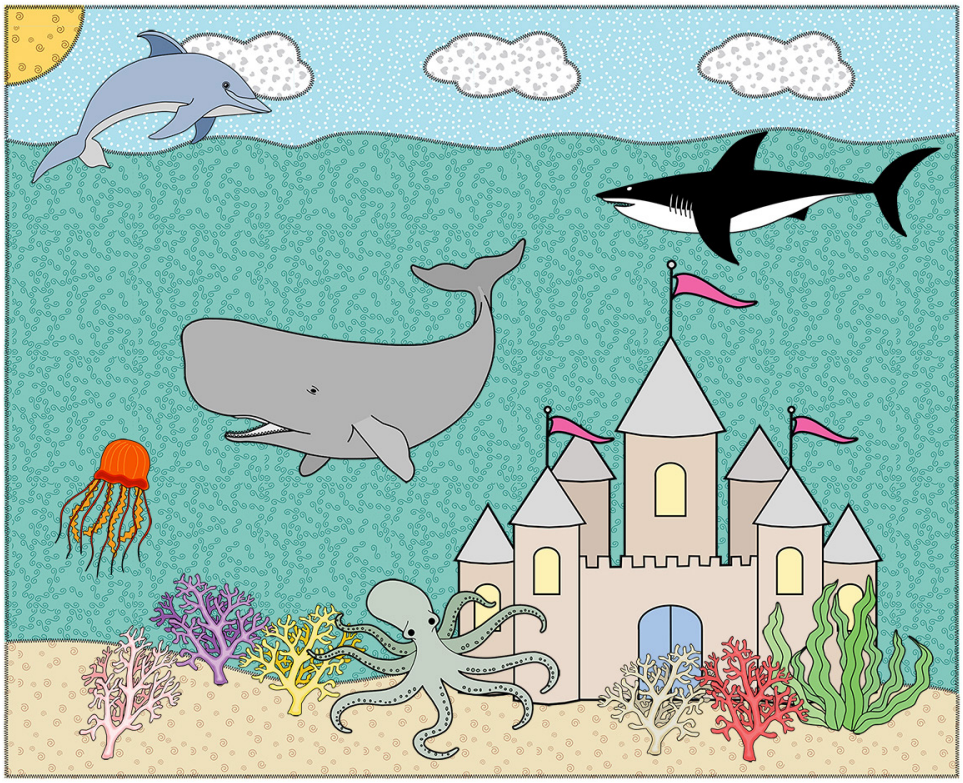

I see one more sea thing.
I see coral.

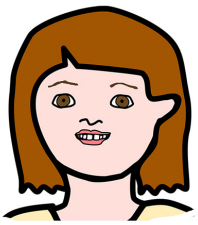

 PageProArts - Copyright © 2013 All Rights

Number/Size/Color/Place - 17

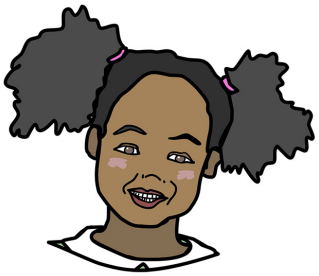

How many sea things do you see, now?

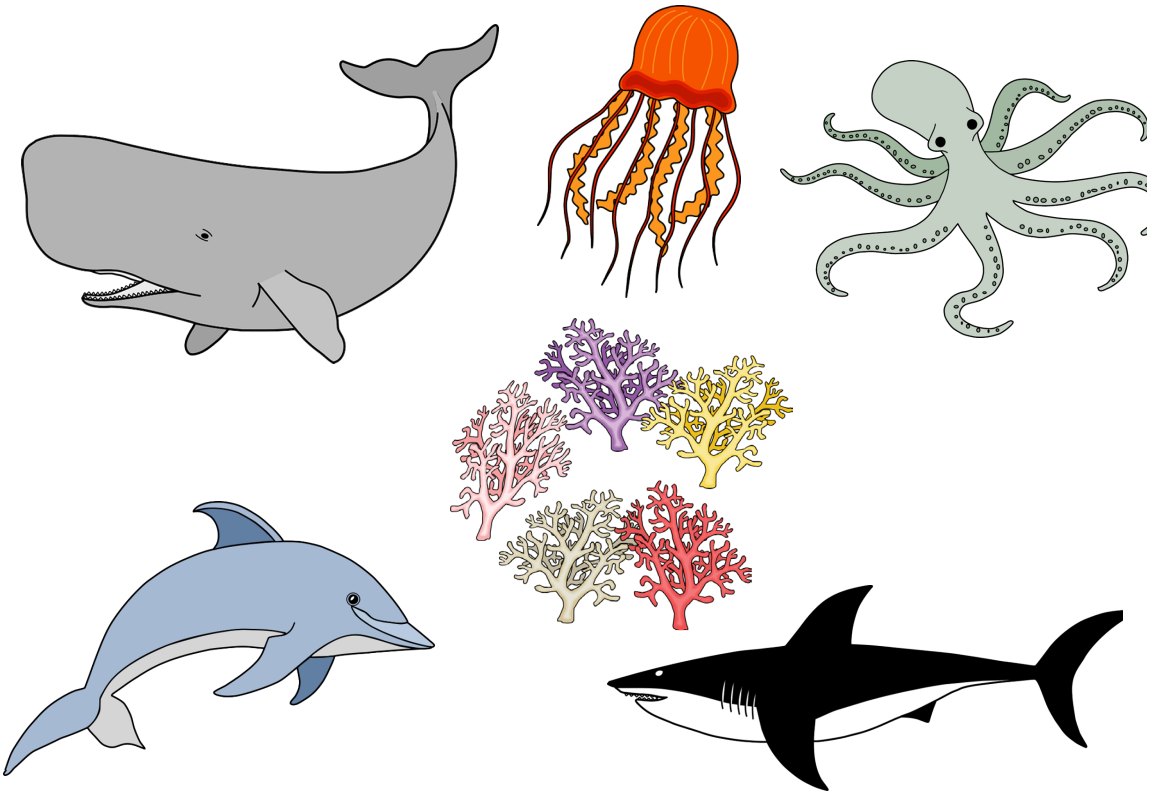

6

6 sea things

6

I see **six** sea things.
I see a **whale**, a **shark**,
an **octopus**, a **jellyfish**,
a **dolphin**, and **coral**.

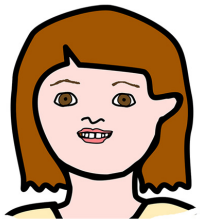

PageProArts - Copyright © 2013 All Rights

Number/Size/Color/Place - 18

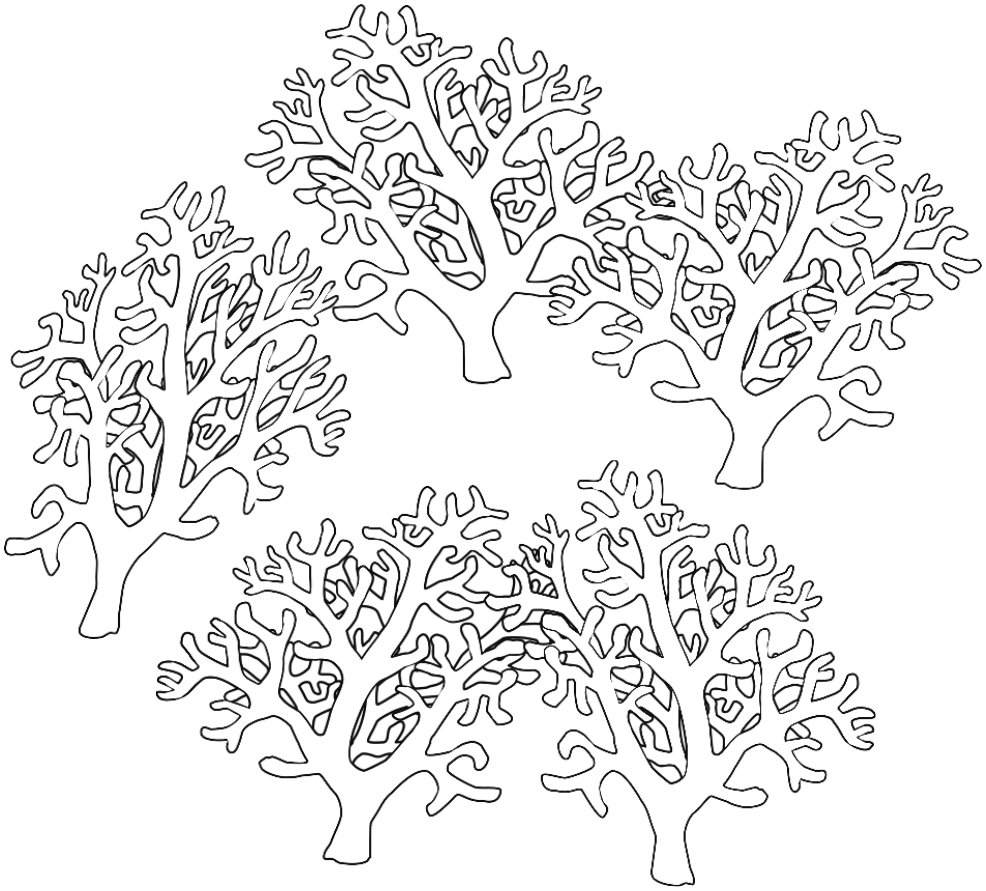

5 coral

1 coral reef

1

 PageProArts - Copyright © 2013 All Rights

Number/Size/Color/Place - 19

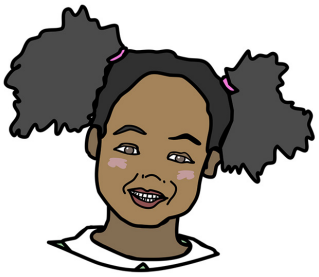

Where are the sea things?

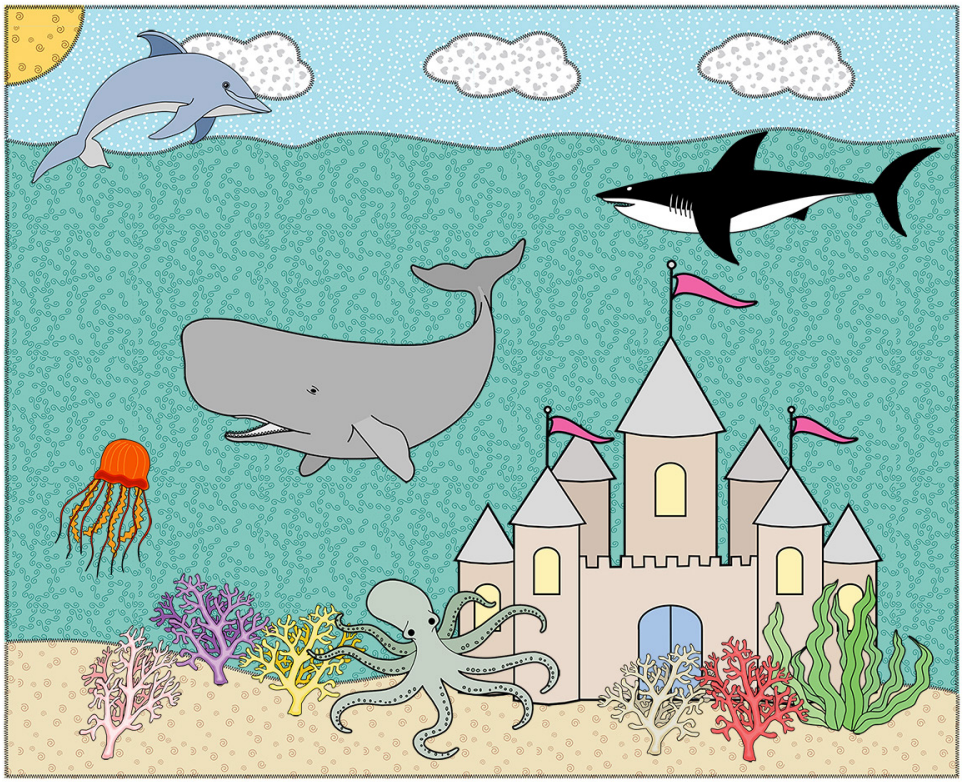

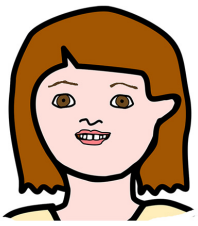

The sea things are in the sea.

 PageProArts - Copyright © 2013 All Rights

Number/Size/Color/Place - 20

More Sea Things

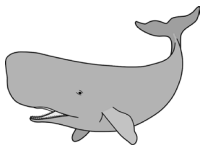						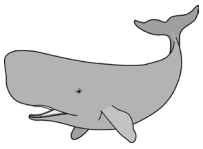
1					=	1

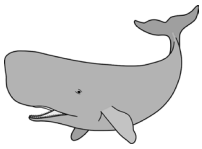	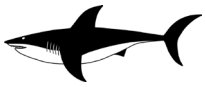					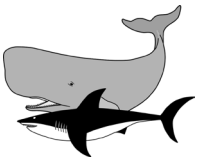
1	1				=	2

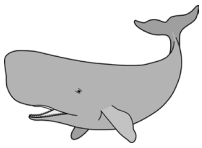	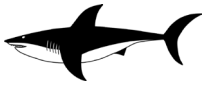	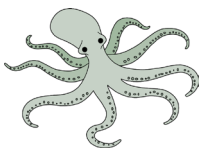				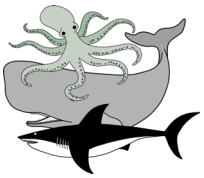
1	1	1			=	3

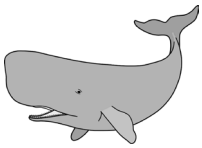	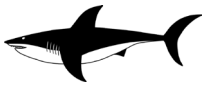	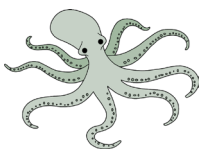	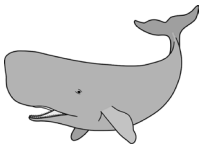	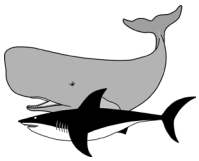		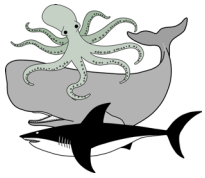
1	1	1	1	2		3

PageProArts - Copyright © 2013 All Rights

Number/Size/Color/Place - 21

More Sea Things

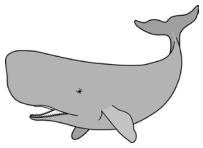	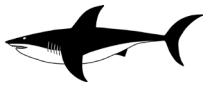	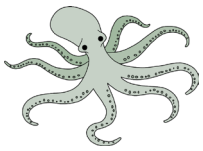	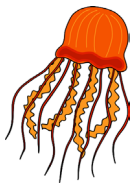			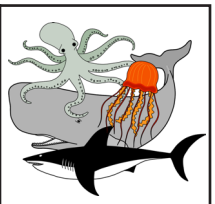
1	1	1	1		=	4

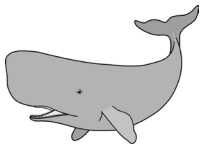	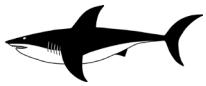	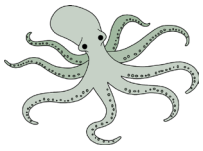	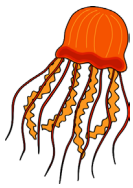	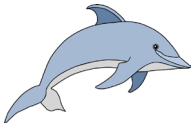		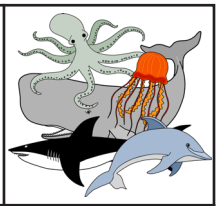
1	1	1	1	1	=	5

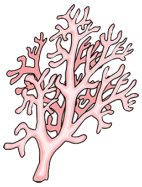	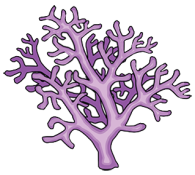	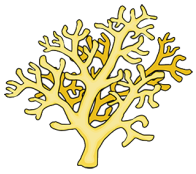	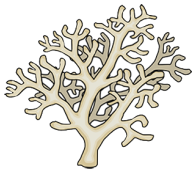	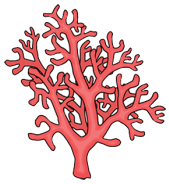		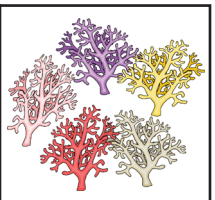
1	1	1	1	1	=	5

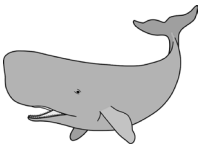	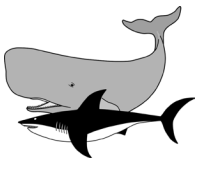	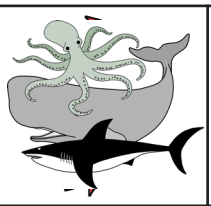	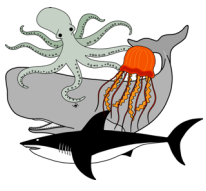	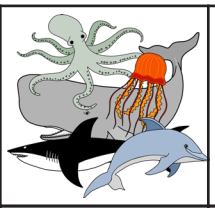		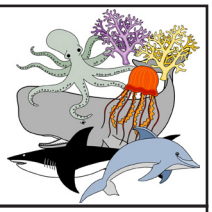
1	2	3	4	5		6

PageProArts - Copyright © 2013 All Rights

Number/Size/Color/Place - 22

More Sea Things

1					=	1

1	1				=	2

1	1	1			=	3

1	1	1	1	2		3

 PageProArts - Copyright © 2013 All Rights

Number/Size/Color/Place - 23

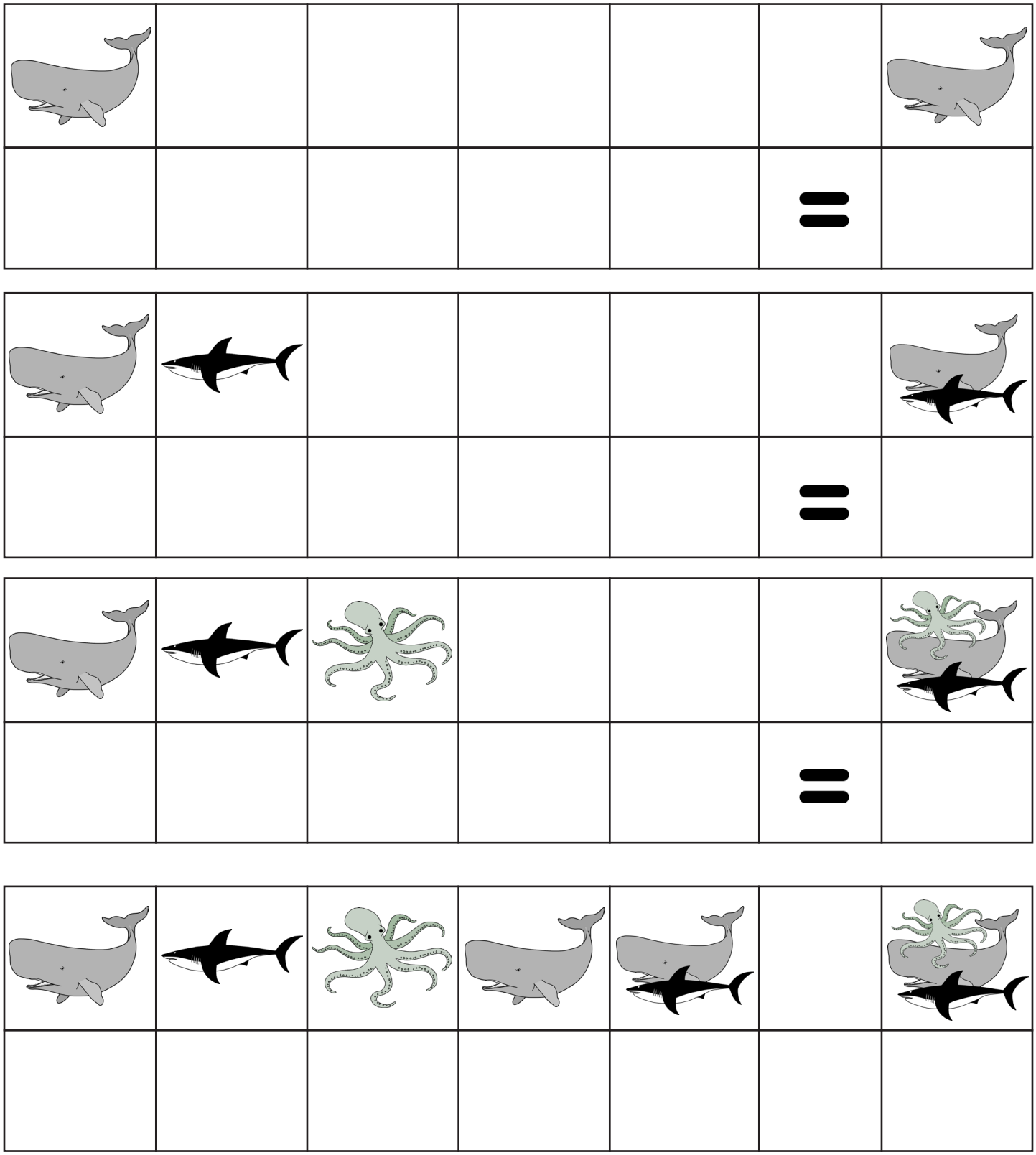

More Sea Things

 PageProArts - Copyright © 2013 All Rights

Number/Size/Color/Place - 24

More Sea Things

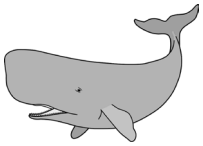

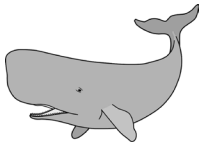

1 + 0 = 1

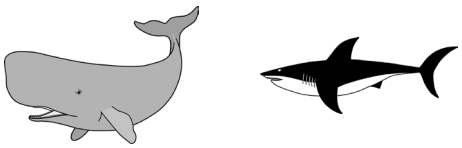

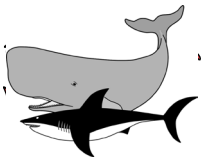

1 + 1 = 2

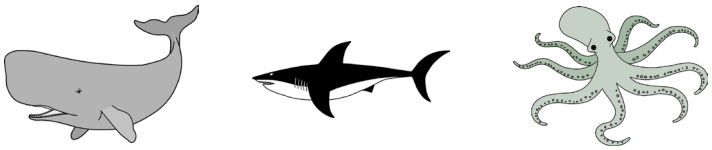

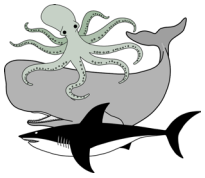

1 + 1 + 1 = 3

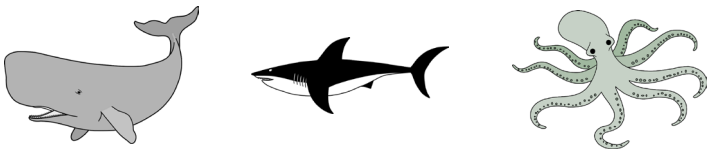

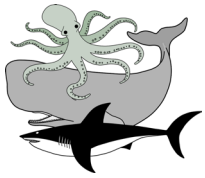

1 + 1 + 1 + 0 = 3

PageProArts - Copyright © 2013 All Rights

Number/Size/Color/Place - 25

More Sea Things

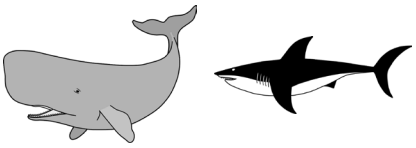

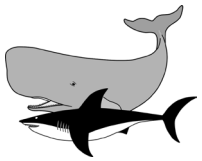

					=	

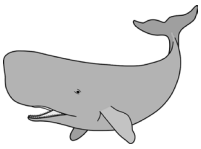

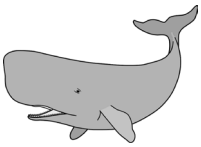

					=	

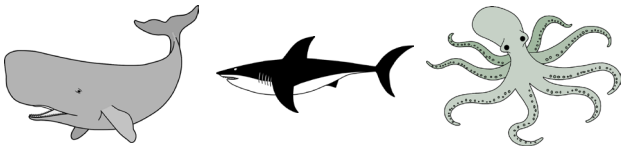

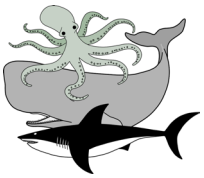

					=	

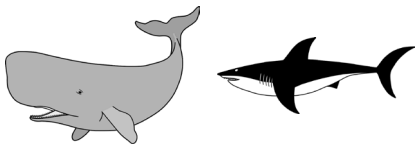

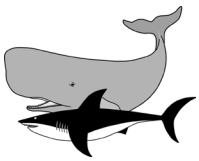

					=	

PageProArts - Copyright © 2013 All Rights

Number/Size/Color/Place - 26

More Sea Things

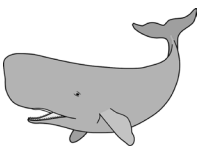	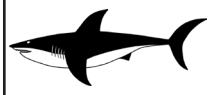	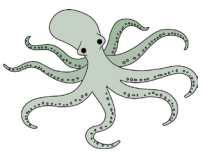				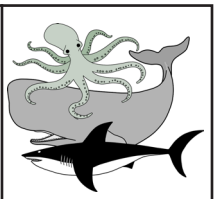
					=	

1	1	1			=	3

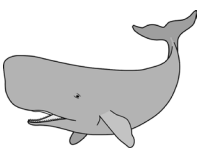		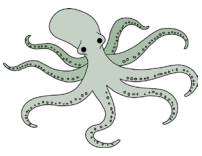				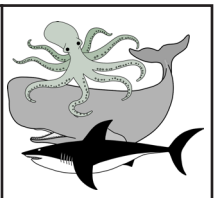
	1				=	

	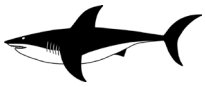					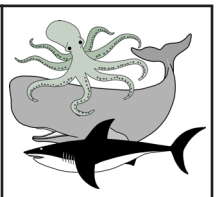
1		1			=	3

PageProArts - Copyright © 2013 All Rights

Number/Size/Color/Place - 27

More Sea Things

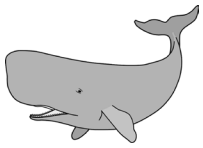	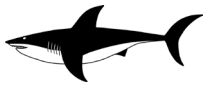	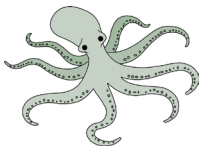	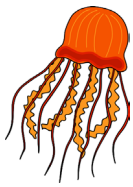			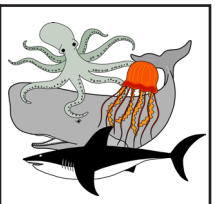
1	1	1	1		=	4

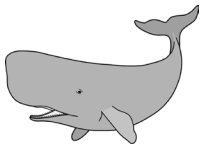	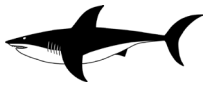	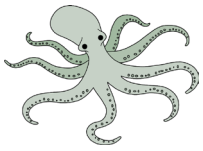	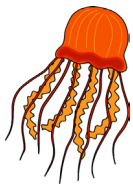	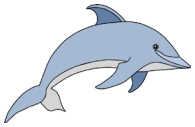		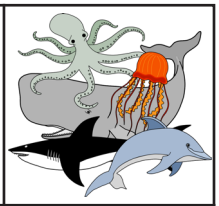
1	1	1	1	1	=	5

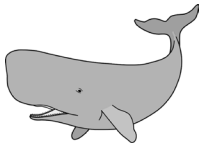	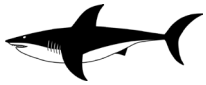	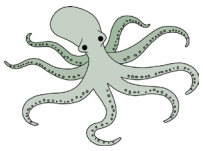	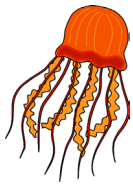			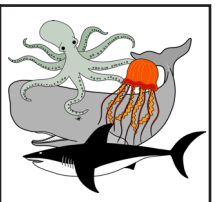
1	1	1	1		=	4

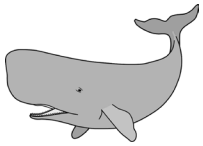	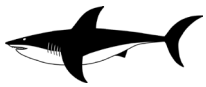	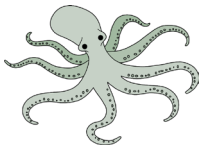	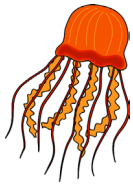	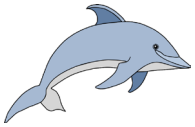		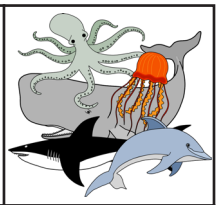
1	1	1	1	1	=	5

PageProArts - Copyright © 2013 All Rights

Number/Size/Color/Place - 28

More Sea Things

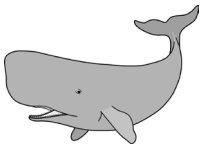	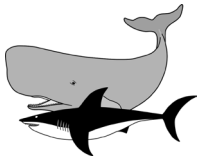	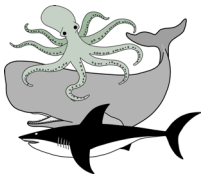	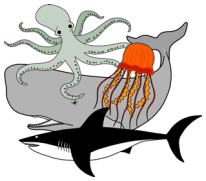	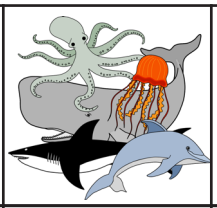		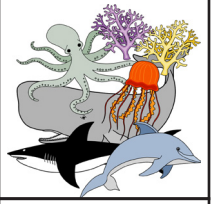
1	2	3	4	5		6

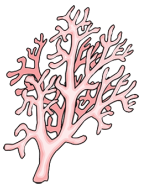	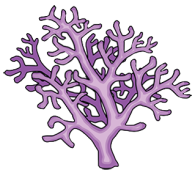	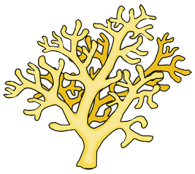	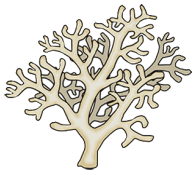	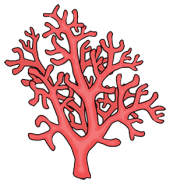	=	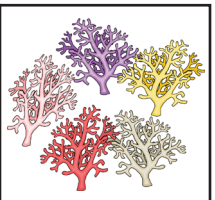
1	1	1	1	1	=	5

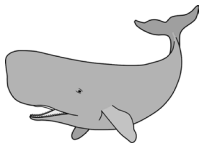	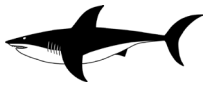	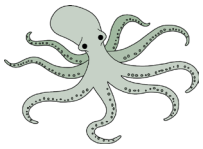	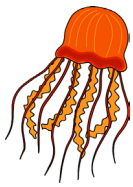	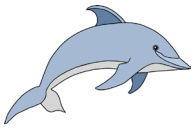		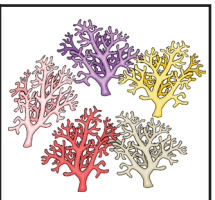
1	1	1	1	1		1

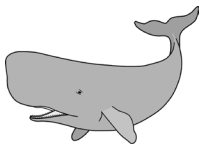	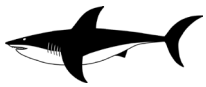	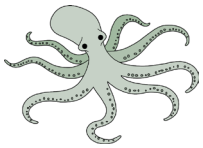	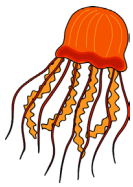	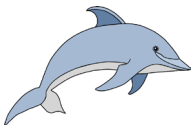	=	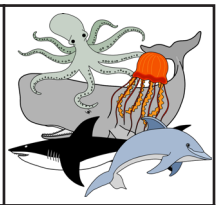
1	1	1	1	1	=	5

PageProArts - Copyright © 2013 All Rights

Number/Size/Color/Place - 29

More Sea Things

 PageProArts - Copyright © 2013 All Rights